7.3

THE PYTHAGOREAN THEOREM (DAY 2)

Practice

1)

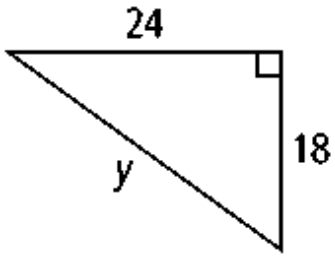

Find the missing length.

Practice

2)

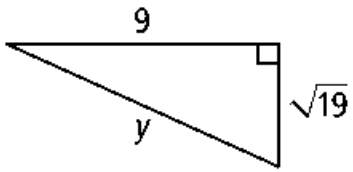

Find the missing length.

Practice

3)

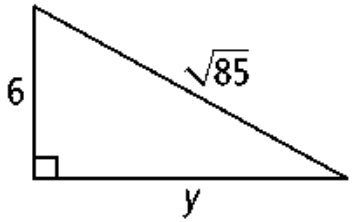

Find the missing length.

Practice

4)

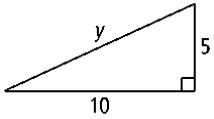

Find the missing length. Approximate your answer to the nearest tenth.